QUANTOS ANIMAIS TEMOS DE CADA?

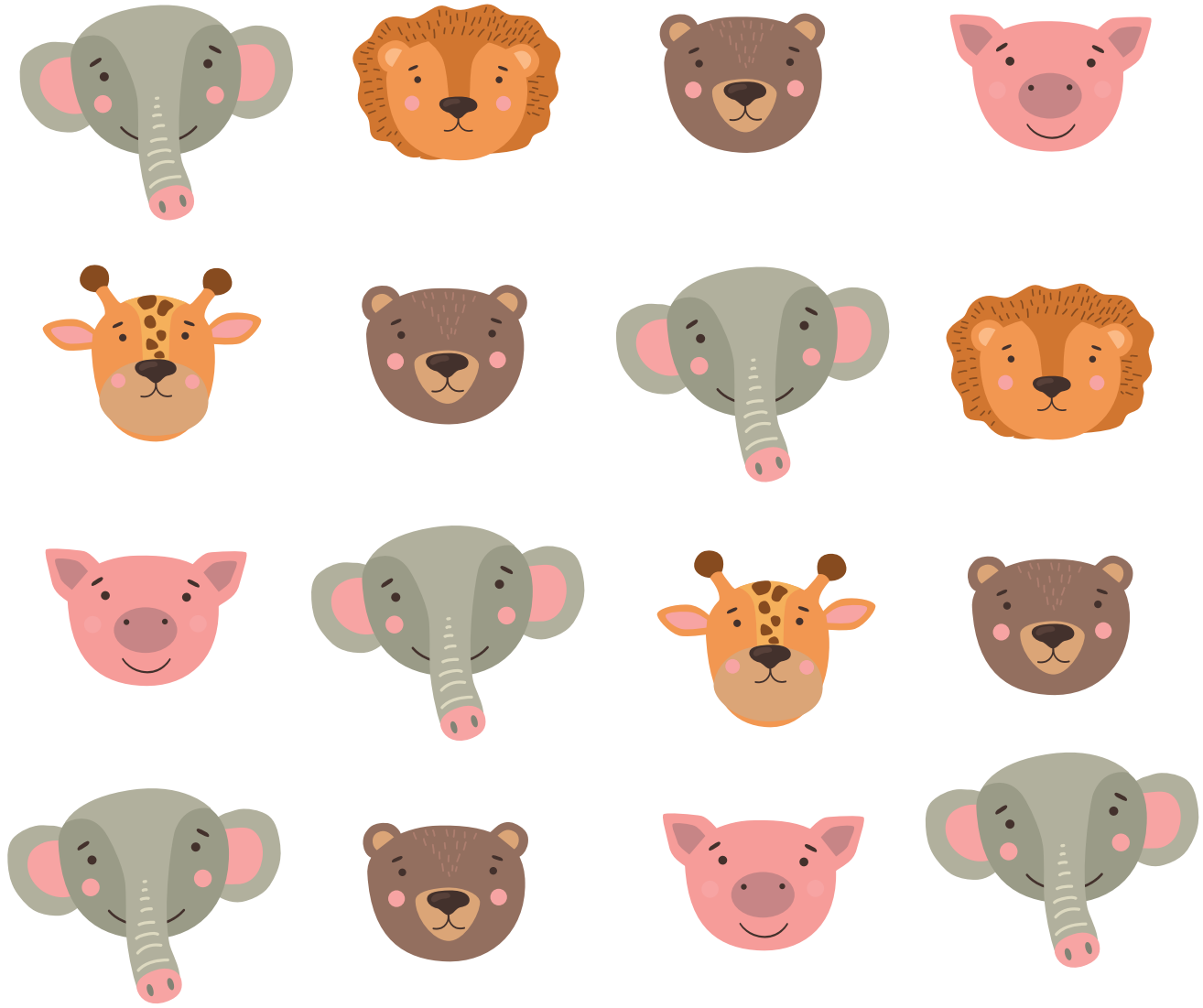

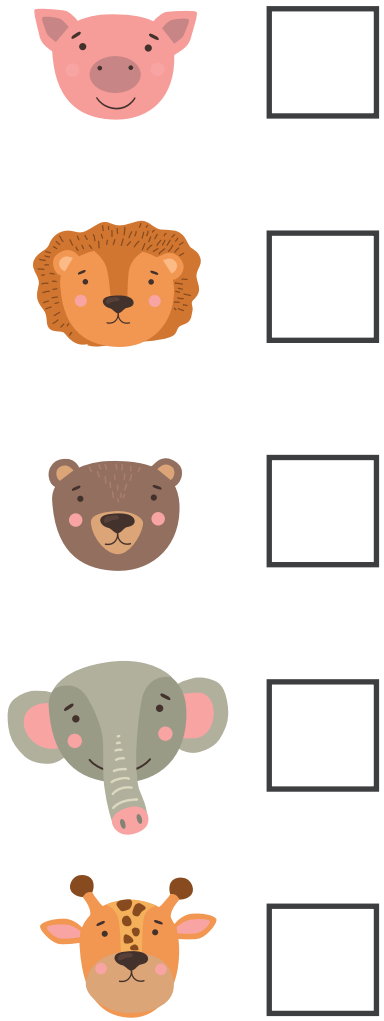

WWW.CAROLFONOTERAPIA.COM

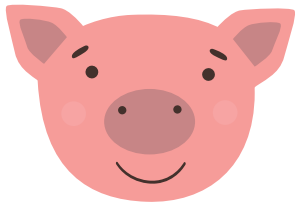

WWW.CAROLFONOTERAPIA.COM

1

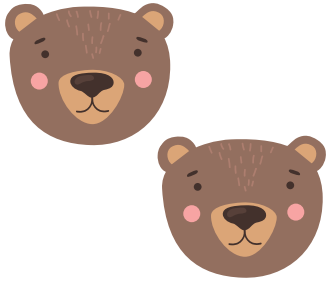

WWW.CAROLFONOTERAPIA.COM

2

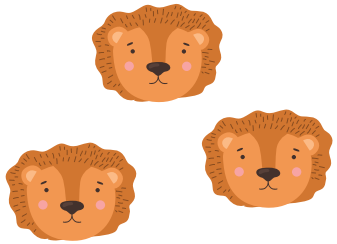

WWW.CAROLFONOTERAPIA.COM

3

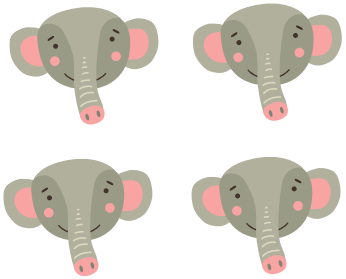

WWW.CAROLFONOTERAPIA.COM

4

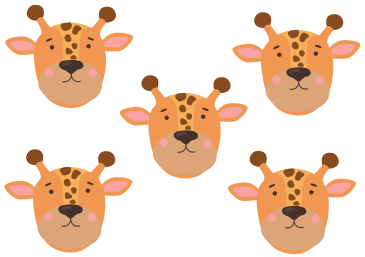

WWW.CAROLFONOTERAPIA.COM

5

CONTANDO ATÉ 5 COM OS ANIMAIS

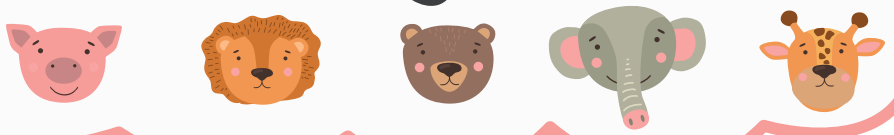

Carolfonoterapia

WWW.CAROLFONOTERAPIA.COM

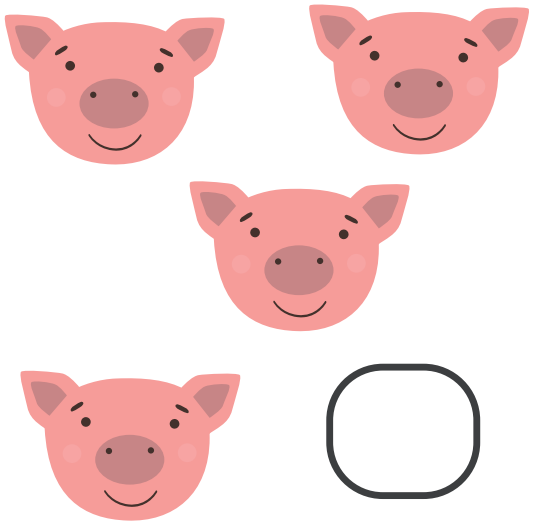

WWW.CAROLFONOTERAPIA.COM

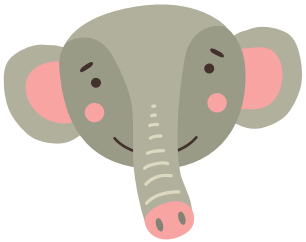

WWW.CAROLFONOTERAPIA.COM

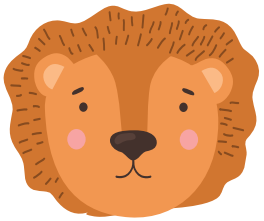

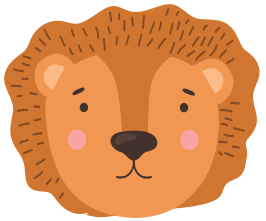

WWW.CAROLFONOTERAPIA.COM

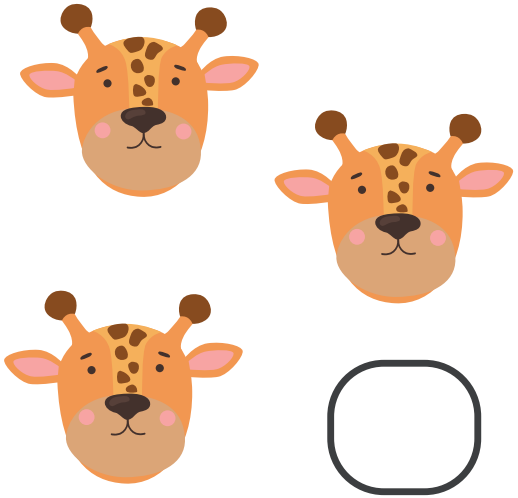

WWW.CAROLFONOTERAPIA.COM

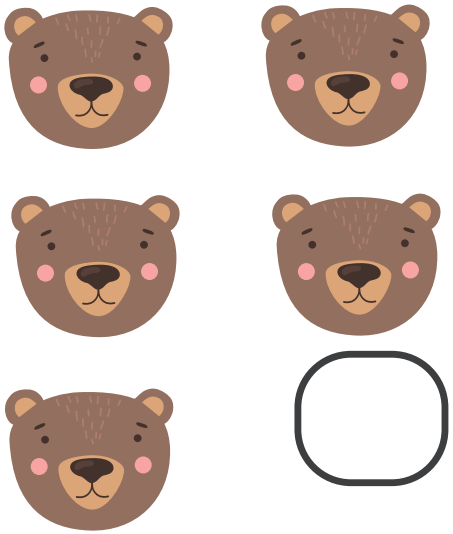

WWW.CAROLFONOTERAPIA.COM

ESCREVA QUANTOS ANIMAIS TEM EM CADA FICHA

WWW.CAROLFONOTERAPIA.COM